Ejercicio 51

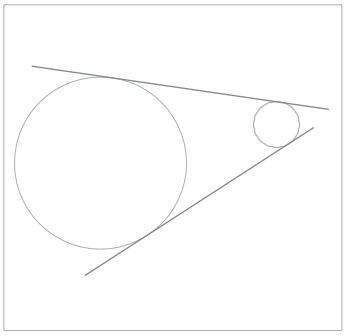

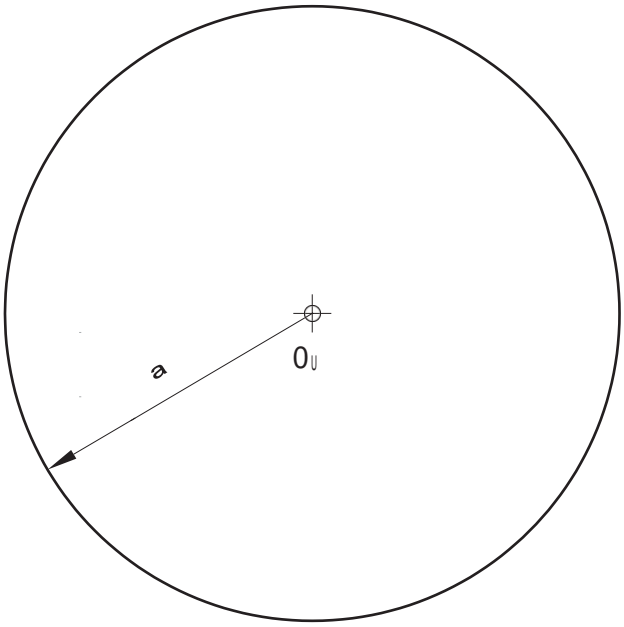

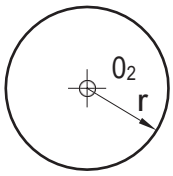

Traza las RECTAS tangentes COMUNES exteriores a dos CIRCUNFERENCIAS de CENTROS **O**1 y **O**2 dadas.

Ejercicio 52

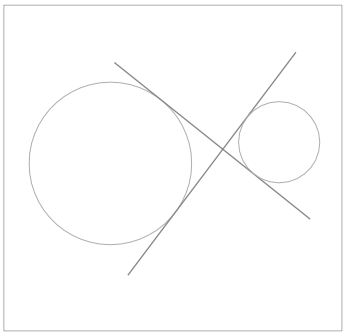

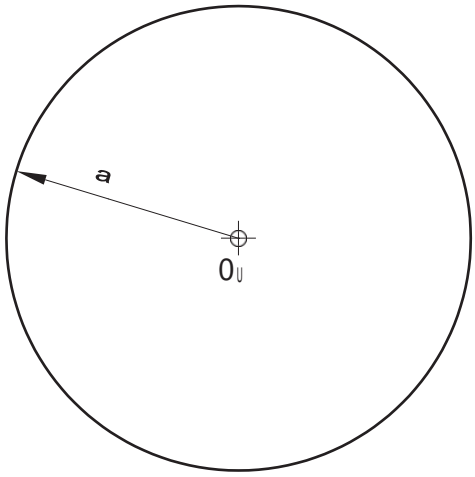

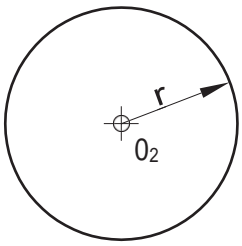

Traza las RECTAS tangentes COMUNES interiores a dos CIRCUNFERENCIAS de CENTROS **O**1 y **O**2 dadas.

Nombre:

LÁMINA Nº: 019

TANGENCIAS

NOTA: